**Cambridge International Examinations**
Cambridge International General Certificate of Secondary Education

**GEOGRAPHY** **0460/42**

Paper 4 Alternative to Coursework **February/March 2017**

INSERT

**1 hour 30 minutes**

**READ THESE INSTRUCTIONS FIRST**

The Insert contains Figs. 1 and 2, Tables 1, 2 and 6 for Question 1, and Photographs A, B, C and D, Figs. 6A, 6B, 7A, 7B, 8A and 8B for Question 2.

The Insert is **not** required by the Examiner.

This document consists of **13** printed pages and **3** blank pages.

DC (ST/SG) 126012/4
© UCLES 2017

CAMBRIDGE International Examinations

**[Turn over**

**Fig. 1 for Question 1**

**Traffic recording sheet**

| Day: | | | | | Date: | | | | |
|---|---|---|---|---|---|---|---|---|---|
| Road: | | | | | Going into / out of the town centre | | | | |
| Vehicle category | Time: 08.00–09.00 | | Time: 12.00–13.00 | | Time: 17.00–18.00 | | | | |
| | | Total | | Total | | Total | | | |
| Bicycles / motor bikes | | | | | | | | | |
| | | Total | | Total | | Total | | | |
| Cars / taxis | | | | | | | | | |
| | | Total | | Total | | Total | | | |
| Vans / minibuses | | | | | | | | | |
| | | Total | | Total | | Total | | | |
| Lorries / buses | | | | | | | | | |
| Total of all vehicles | | | | | | | | | |

**Fig. 1**

© UCLES 2017

**Fig. 2 for Question 1**

**Sketch map of roads where traffic survey took place**

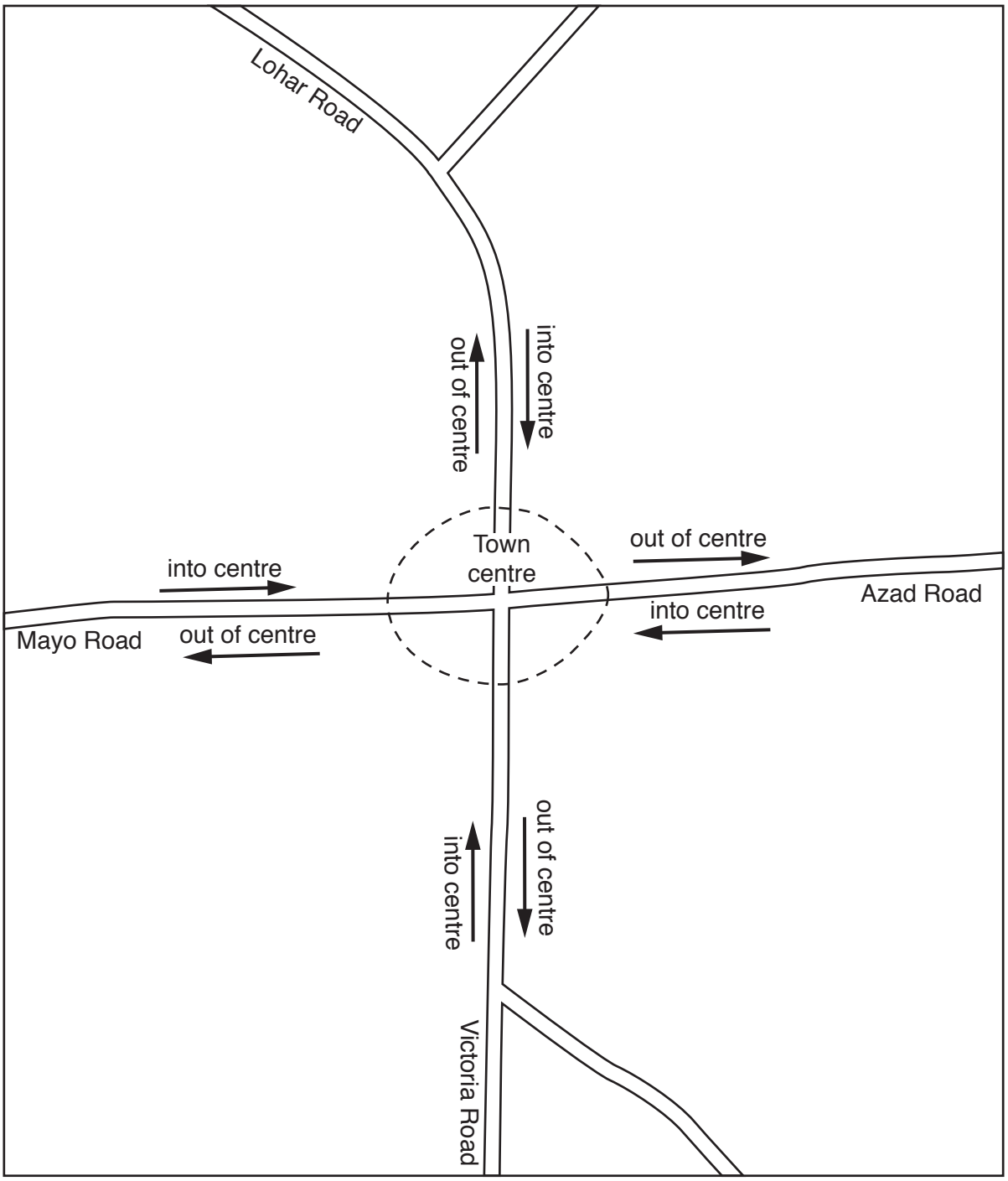


**Fig. 2**

**Table 1 for Question 1**

**Results of traffic count**

| Road | 08.00–09.00 | 12.00–13.00 | 17.00–18.00 |
|---|---|---|---|
| | | | |
| Lohar Road going into town centre | 283 | 102 | 157 |
| Lohar Road going out of town centre | 117 | 67 | 286 |
| | | | |
| Azad Road going into town centre | 302 | 153 | 193 |
| Azad Road going out of town centre | 160 | 98 | 313 |
| | | | |
| Victoria Road going into town centre | 284 | 74 | 128 |
| Victoria Road going out of town centre | 200 | 93 | 294 |
| | | | |
| Mayo Road going into town centre | **356** | **123** | **237** |
| Mayo Road going out of town centre | 245 | 153 | 368 |

© UCLES 2017

**Table 2 for Question 1**

**Total number of vehicles in the different categories on the four roads**

| Vehicle category | Number |
|---|---|
| | |
| **Lohar Road** | |
| Bicycles / motor bikes | 44 |
| Cars / taxis | 608 |
| Vans / minibuses | 204 |
| Lorries / buses | 156 |
| Total | 1012 |
| | |
| **Azad Road** | |
| Bicycles / motor bikes | 68 |
| Cars / taxis | **747** |
| Vans / minibuses | **266** |
| Lorries / buses | **138** |
| Total | 1219 |
| | |
| **Victoria Road** | |
| Bicycles / motor bikes | 82 |
| Cars / taxis | 658 |
| Vans / minibuses | 188 |
| Lorries / buses | 145 |
| Total | 1073 |
| | |
| **Mayo Road** | |
| Bicycles / motor bikes | 116 |
| Cars / taxis | 896 |
| Vans / minibuses | 283 |
| Lorries / buses | 187 |
| Total | 1482 |

© UCLES 2017

**Table 6 for Question 1**

**Total index scores for traffic flow**

| Road | Time of traffic count | | |
|---|---|---|---|
| | 08.00–09.00 | 12.00–13.00 | 17.00–18.00 |
| Lohar Road going into town centre | 389 | 150 | 259 |
| Lohar Road going out of town centre | 200 | 120 | 391 |
| | | | |
| Azad Road going into town centre | 449 | 207 | 309 |
| Azad Road going out of town centre | 201 | 144 | 430 |
| | | | |
| Victoria Road going into town centre | 390 | 110 | 204 |
| Victoria Road going out of town centre | **300** | **119** | 410 |
| | | | |
| Mayo Road going into town centre | 506 | 178 | 351 |
| Mayo Road going out of town centre | 321 | 201 | 524 |

© UCLES 2017

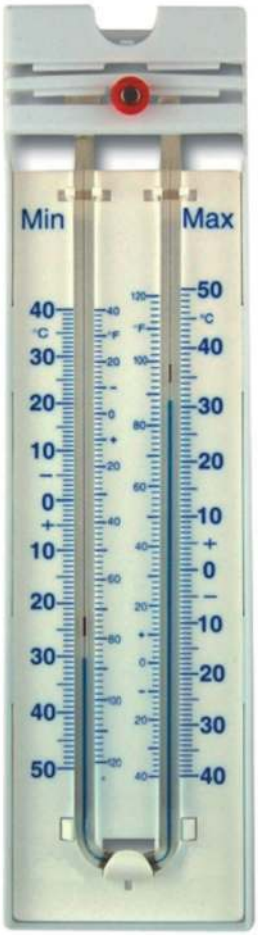

**Photograph A for Question 2**

**Maximum-minimum thermometer**

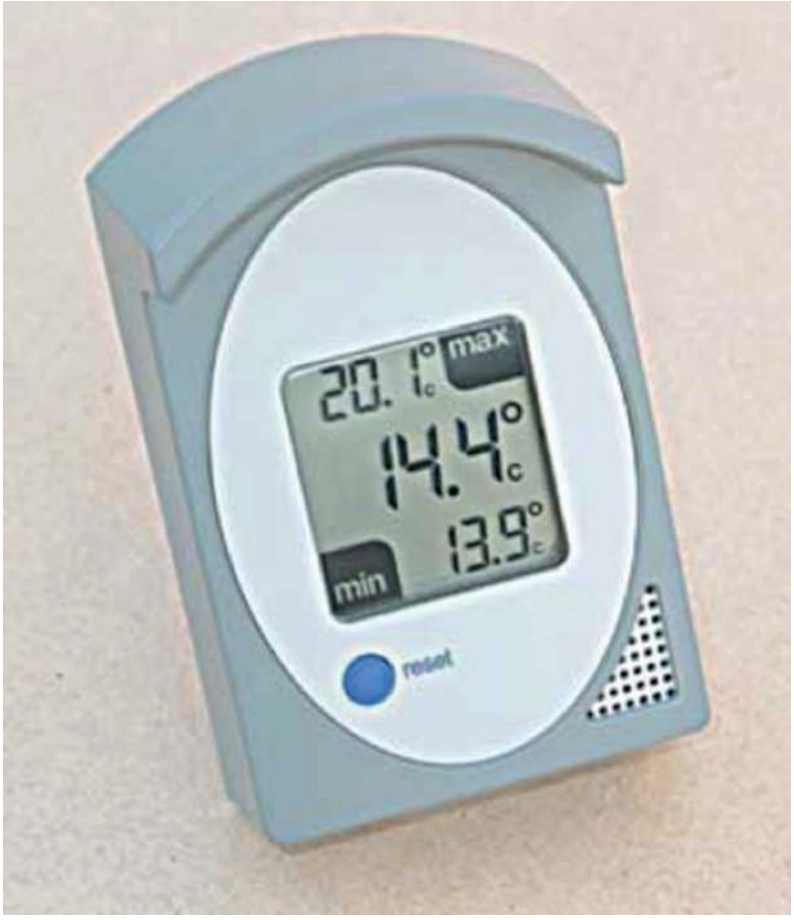

**Photograph B for Question 2**

**Digital maximum-minimum thermometer**

© UCLES 2017

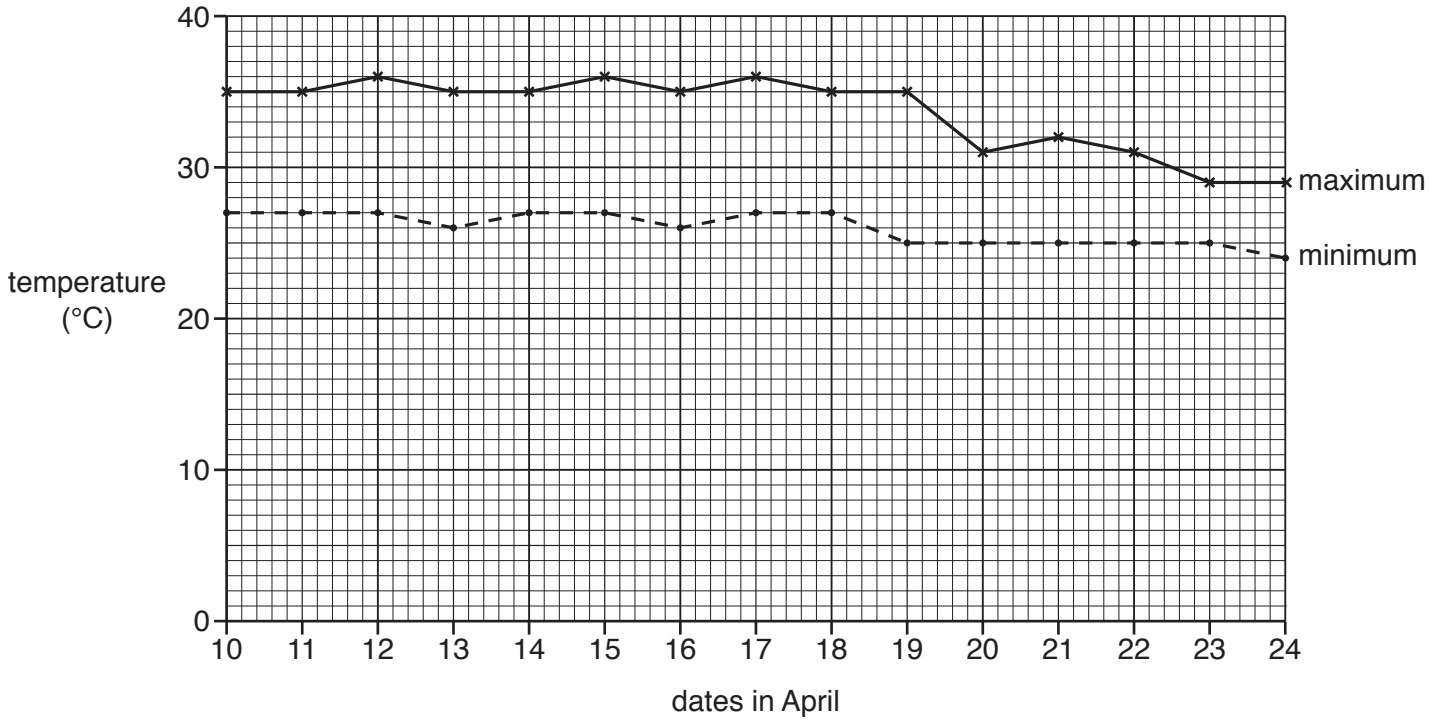

**Figs. 6A and 6B for Question 2**

**Daily maximum and minimum temperatures in Singapore**

**Fig. 6A**

**Daily atmospheric pressure measurements in Singapore**

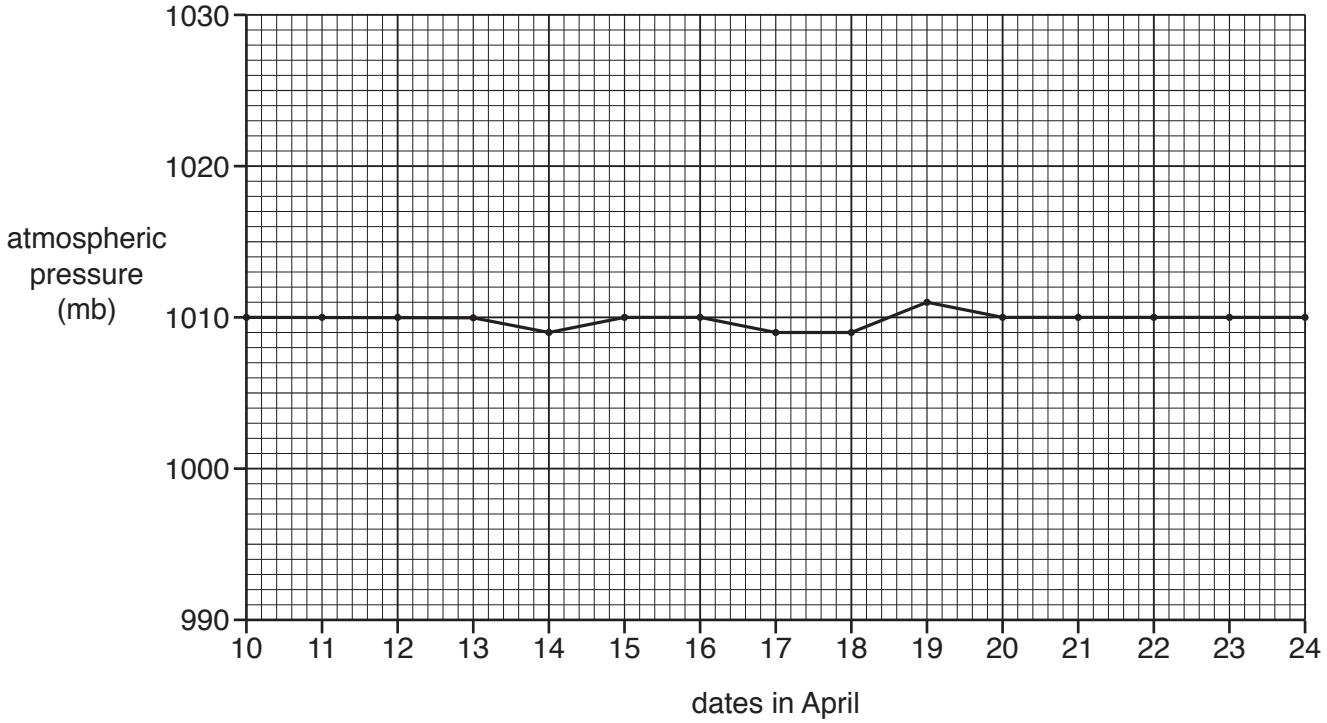


**Fig. 6B**

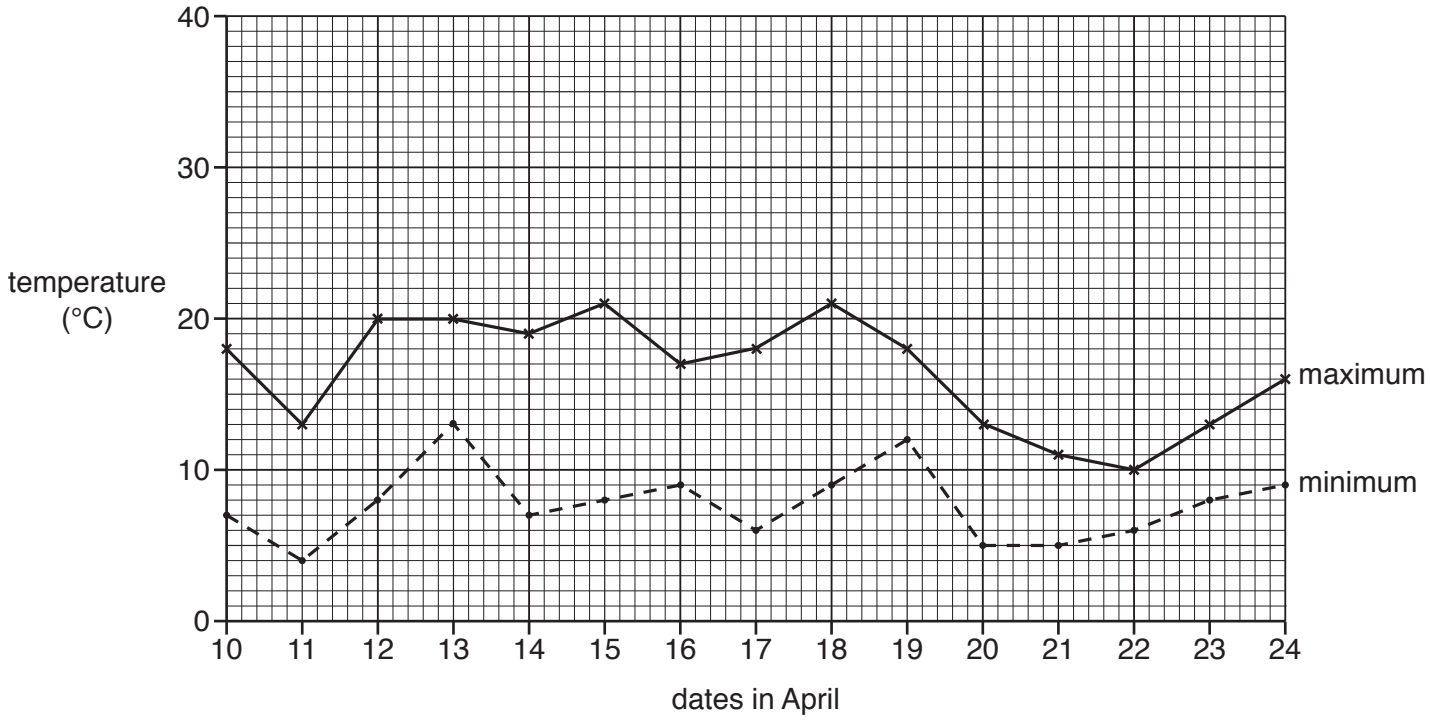

**Figs. 7A and 7B for Question 2**

**Daily maximum and minimum temperatures in Albany, USA**

**Fig. 7A**

**Daily atmospheric pressure measurements in Albany, USA**

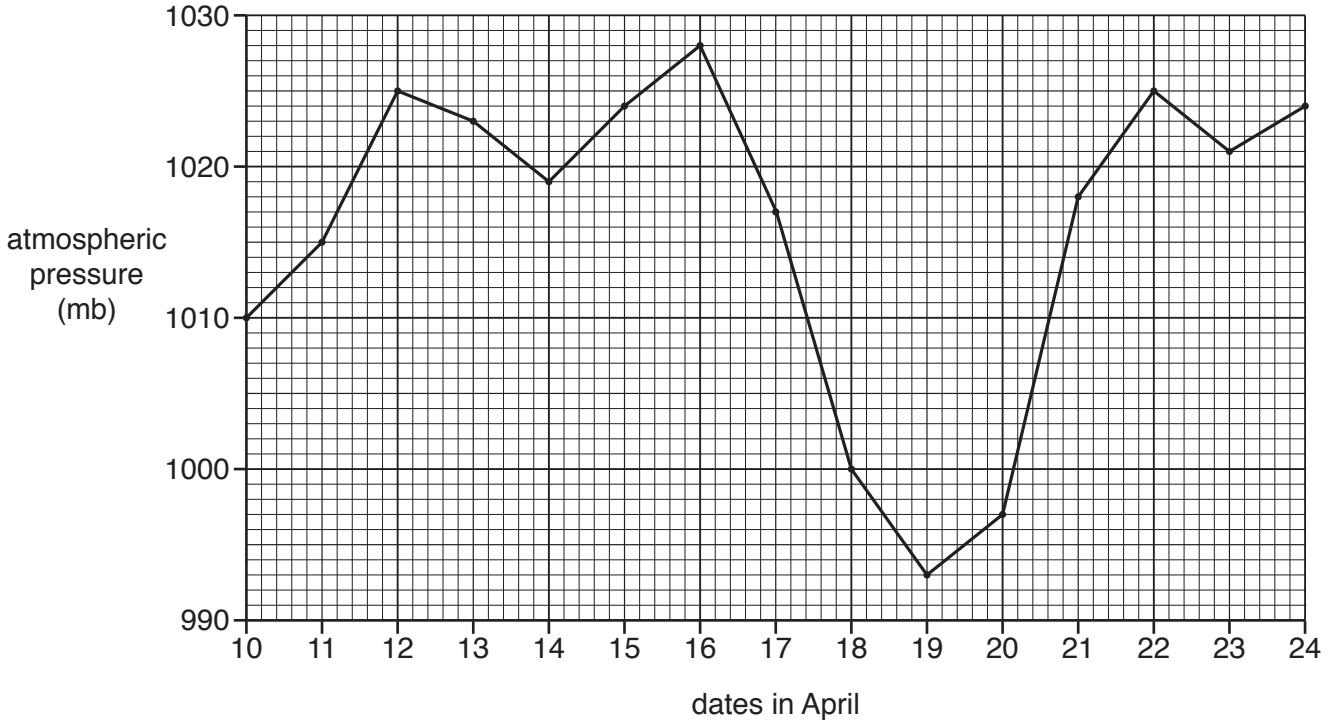


**Fig. 7B**

© UCLES 2017

**Figs. 8A and 8B for Question 2**

**Daily rainfall totals in Singapore**

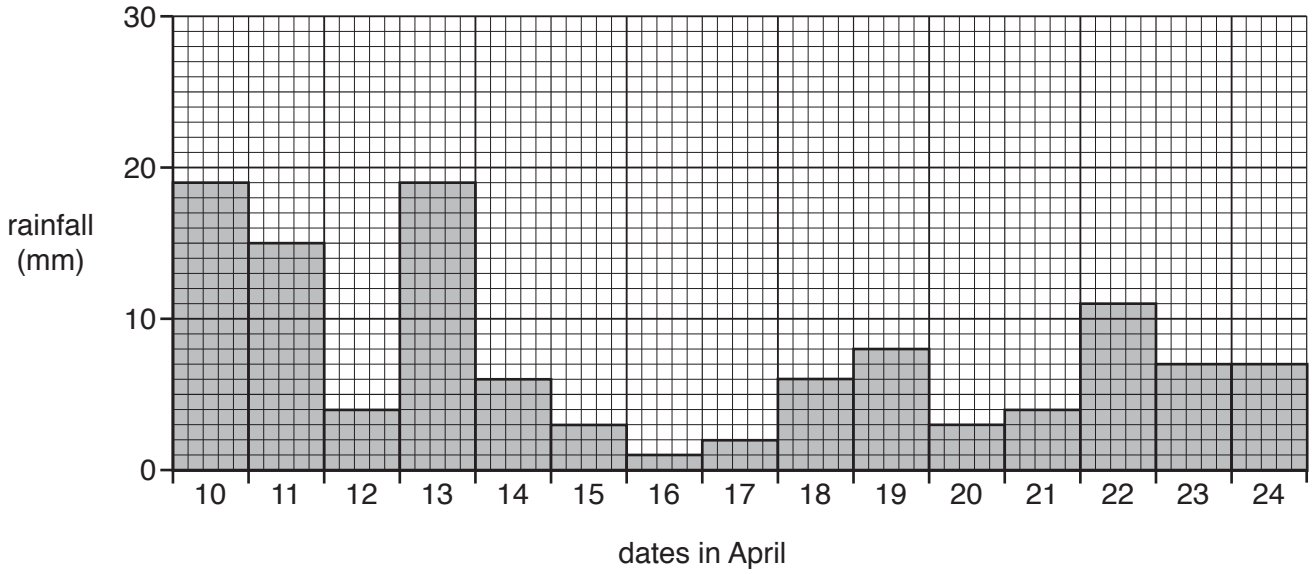


**Fig. 8A**

**Daily rainfall totals in Albany, USA**

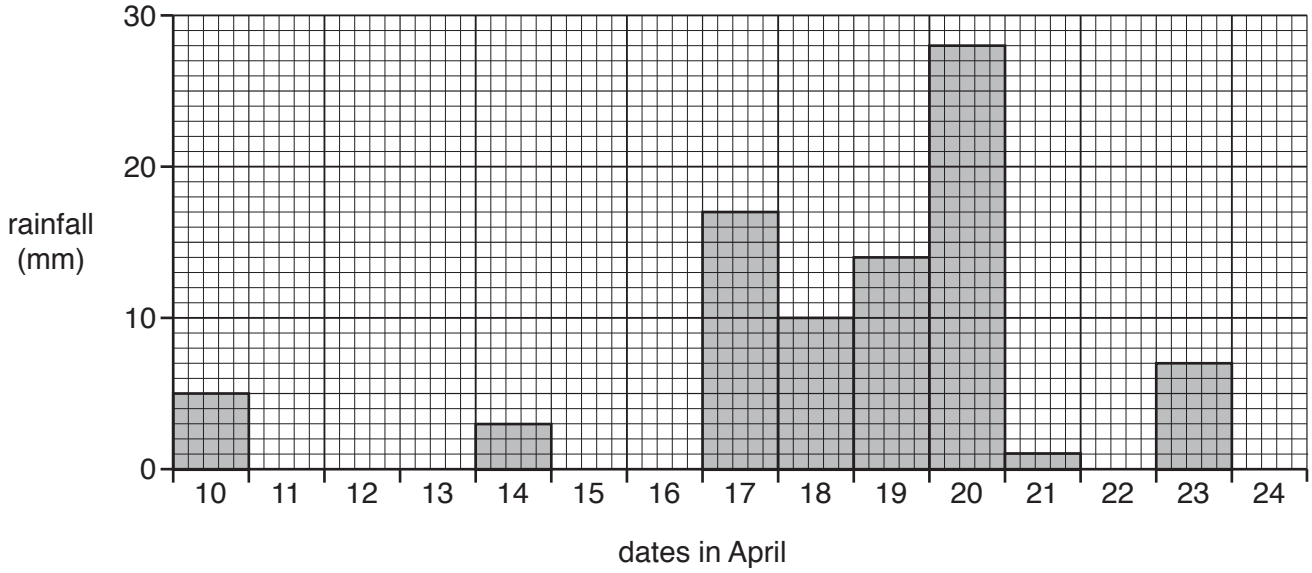


**Fig. 8B**

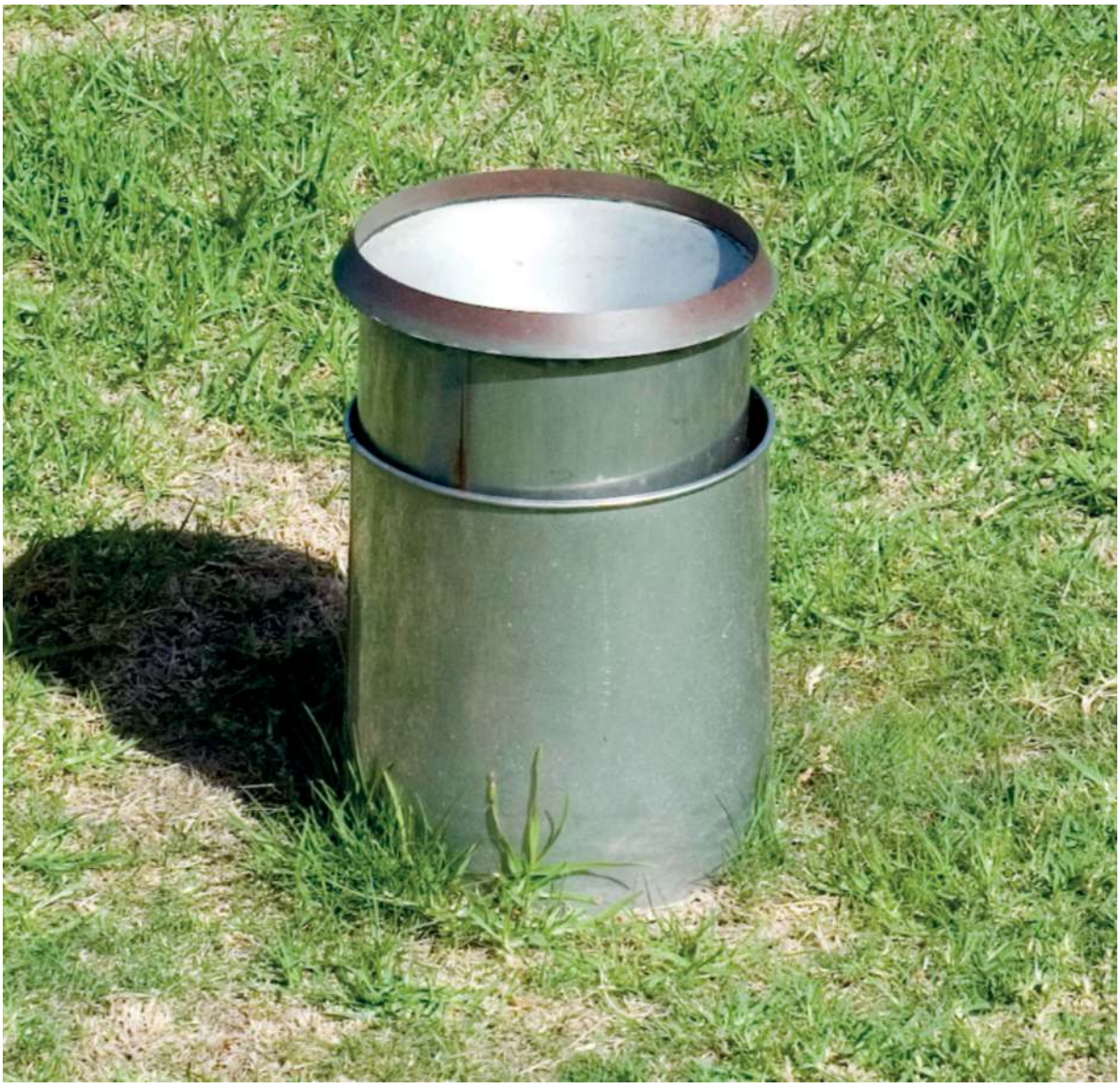

**Photograph C for Question 2**

**Rain gauge**

© UCLES 2017

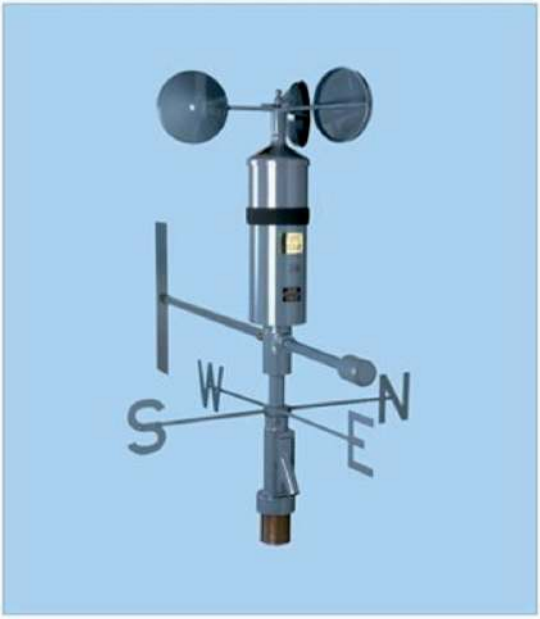

**Photograph D for Question 2**

**Anemometer and wind vane**

© UCLES 2017

**BLANK PAGE**

**BLANK PAGE**

**BLANK PAGE**

Permission to reproduce items where third-party owned material protected by copyright is included has been sought and cleared where possible. Every reasonable effort has been made by the publisher (UCLES) to trace copyright holders, but if any items requiring clearance have unwittingly been included, the publisher will be pleased to make amends at the earliest possible opportunity.

To avoid the issue of disclosure of answer-related information to candidates, all copyright acknowledgements are reproduced online in the Cambridge International Examinations Copyright Acknowledgements Booklet. This is produced for each series of examinations and is freely available to download at www.cie.org.uk after the live examination series.

Cambridge International Examinations is part of the Cambridge Assessment Group. Cambridge Assessment is the brand name of University of Cambridge Local Examinations Syndicate (UCLES), which is itself a department of the University of Cambridge.

© UCLES 2017